PhyzSpringboard: Introduction to Work

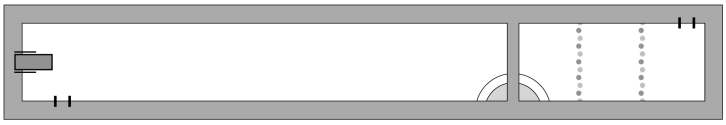

Work is a means by which energy can enter or leave an object or system. When positive work is done on an object, the object gains energy. When negative work is done on an object, the object loses energy. When the work done on an object is zero, the object's energy is left unchanged.

When work is done on an object, a force is applied to the object and the object undergoes a displacement. A relationship exists between the type of work done on an object and the relative directions of force and displacement during the interaction. Consider each situation below. Draw the force and displacement vectors in each case and determine whether positive, negative, or no work is done. (Remember to justify your conclusion in terms of energy gain or loss.)

1.

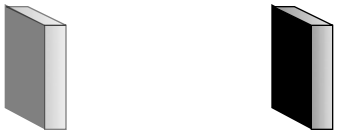

Throwing an eraser.

2.

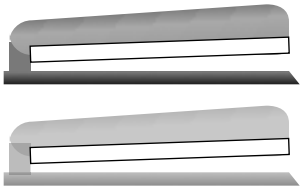

Lifting a stapler.

3.

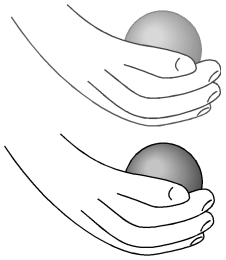

Catching a falling ball.

4. Lowering a chair from table height to the floor.
(You draw it!)

What correlation—if any—is apparent between the sign of the work done and the relative directions of force and displacement?

The work done on an object is positive when

The work done on an object is negative when

The Book of Phyz © Dean Baird. All rights reserved.

5.

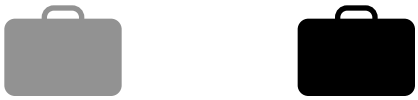

Carrying a briefcase across the room.

6. Pushing a book across a table.
   a.

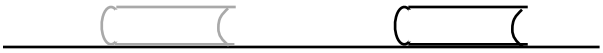

What kind of work does the "pusher" do?

   b.

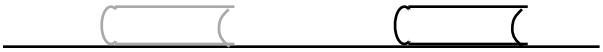

What else is going on here?

7. Consider a stationary sled with two ropes attached—one to the front and one to the rear.
   a.

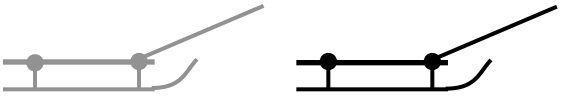

If the front rope is pulled forward, the sled speeds up.

      i. The sled __gains energy __loses energy.

      ii. The work done is __positive __negative __zero.

      iii. The force and displacement vectors are __parallel __antiparallel __perpendicular __something else.

   b.

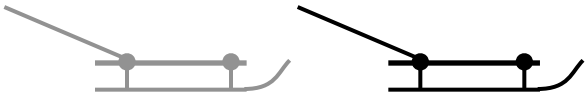

If the sled is moving and the rear rope is pulled backward, the sled slows down.

      i. The sled __gains energy __loses energy.

      ii. The work done is __positive __negative __zero.

      iii. The force and displacement vectors are __parallel __antiparallel __perpendicular __something else.

Do these new findings agree with the conclusion drawn after exercise 4? If not, what modifications are called for?

The angle between the force and displacement vectors is given the symbol ϕ. Restate the conclusions above in terms of ranges of the angle ϕ.

The Book of Phyz © Dean Baird. All rights reserved.