PhyzJob: Conservation of Momentum Number Puzzles

PART 2: VELOCITY

INSTRUCTIONS: In each of the scenarios below, some information regarding the system (or elements within the system) is given. Determine the missing speed based on what you know about conservation of momentum.

1. A Stationary Bomb Explodes.

BEFORE

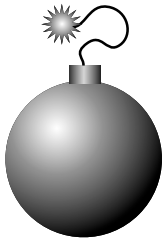

$v = 0$ m/s

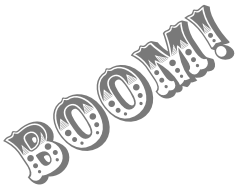

AFTER

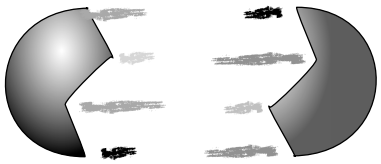

$m_1 = 7.0$ kg
$v_1' = -1.43$ m/s

$m_2 = 3.0$ kg
$v_2' = ?$

DON'T THINK:	$p = p'$
	$p_1 + p_2 = p_1' + p_2'$
	$m_1v_1 + m_2v_2 = m_1v_1' + m_2v_2'$
THINK:	$v_1 = v_2 = v = 0$
APPLY:	$0 = m_1v_1' + m_2v_2'$

SOLVE:

$0 = m_1v_1' + m_2v_2'$

$m_2v_2' = -m_1v_1'$

$v_2' = -m_1v_1'/m_2$

$v_2' = -7.0 \text{ kg} \cdot -1.43 \text{ m/s} / 3.0 \text{ kg}$

$v_2' = 3.3$ m/s

2. Moving Blobs of Clay Collide.

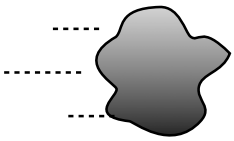

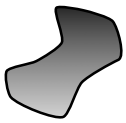

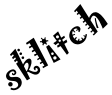

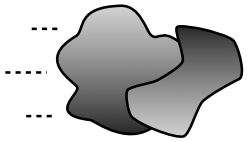

$m_1 = 5.0$ kg
$v_1 = 8.0$ m/s

$m_2 = 3.0$ kg
$v_2 = 0$ m/s

$v' = ?$

DON'T THINK:	$p = p'$
	$p_1 + p_2 = p_1' + p_2'$
	$m_1v_1 + m_2v_2 = m_1v_1' + m_2v_2'$
THINK:	$v_2 = 0$, $v_1' = v_2' = v'$
APPLY:	$m_1v_1 = m_1v' + m_2v'$

The Book of Phyz © Dean Baird. All rights reserved.

3.

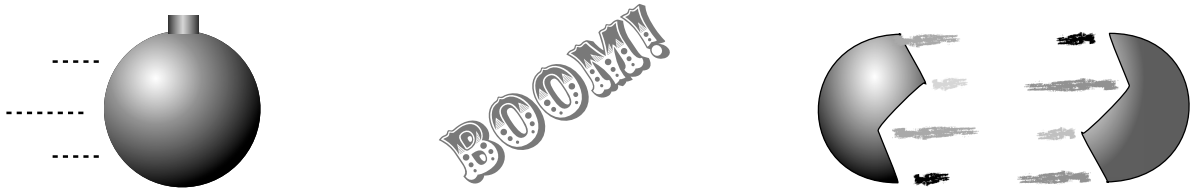

A Moving Bomb Explodes.

$m_1 = 6.0$ kg $m_2 = 4.0$ kg $v = +9.0$ m/s $v_1' = -7.5$ m/s $v_2' = ?$

$$p = p'$$

$$p_1 + p_2 = p_1' + p_2'$$

$$m_1v_1 + m_2v_2 = m_1v_1' + m_2v_2'$$

$$v_1 = v_2 = v$$

4.

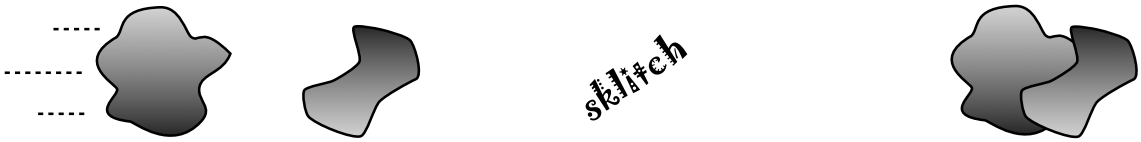

Moving Blobs of Clay Collide. (YOU draw the "speed lines.")

$m_1 = 8.0$ kg $m_2 = 5.0$ kg $v' = ?$
$v_1 = +4.0$ m/s $v_2 = -2.0$ m/s

$$p = p'$$

$$p_1 + p_2 = p_1' + p_2'$$

$$m_1v_1 + m_2v_2 = m_1v_1' + m_2v_2'$$

5.

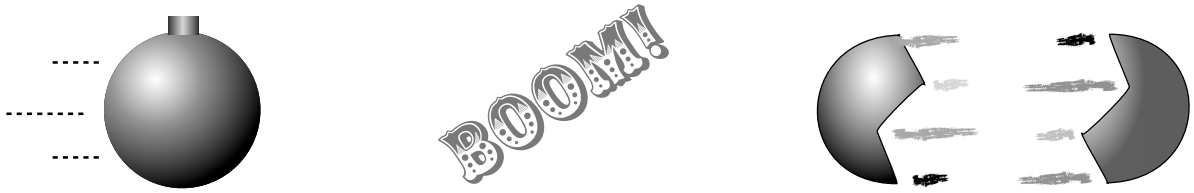

A Moving Bomb Explodes.

$m_1 = 4.0$ kg $m_2 = 3.0$ kg $v_1' = -5.0$ m/s $v_2' = +12$ m/s
$v = ?$

5. 25 m/s 3. 34 m/s 4. 7.7 m/s 2. 5.3 m/s

The Book of Phyz © Dean Baird. All rights reserved.